DAV POLICE PUBLIC SCHOOL, PANCHKULA

Class -UKG

Subject – Maths

Worksheet

1.

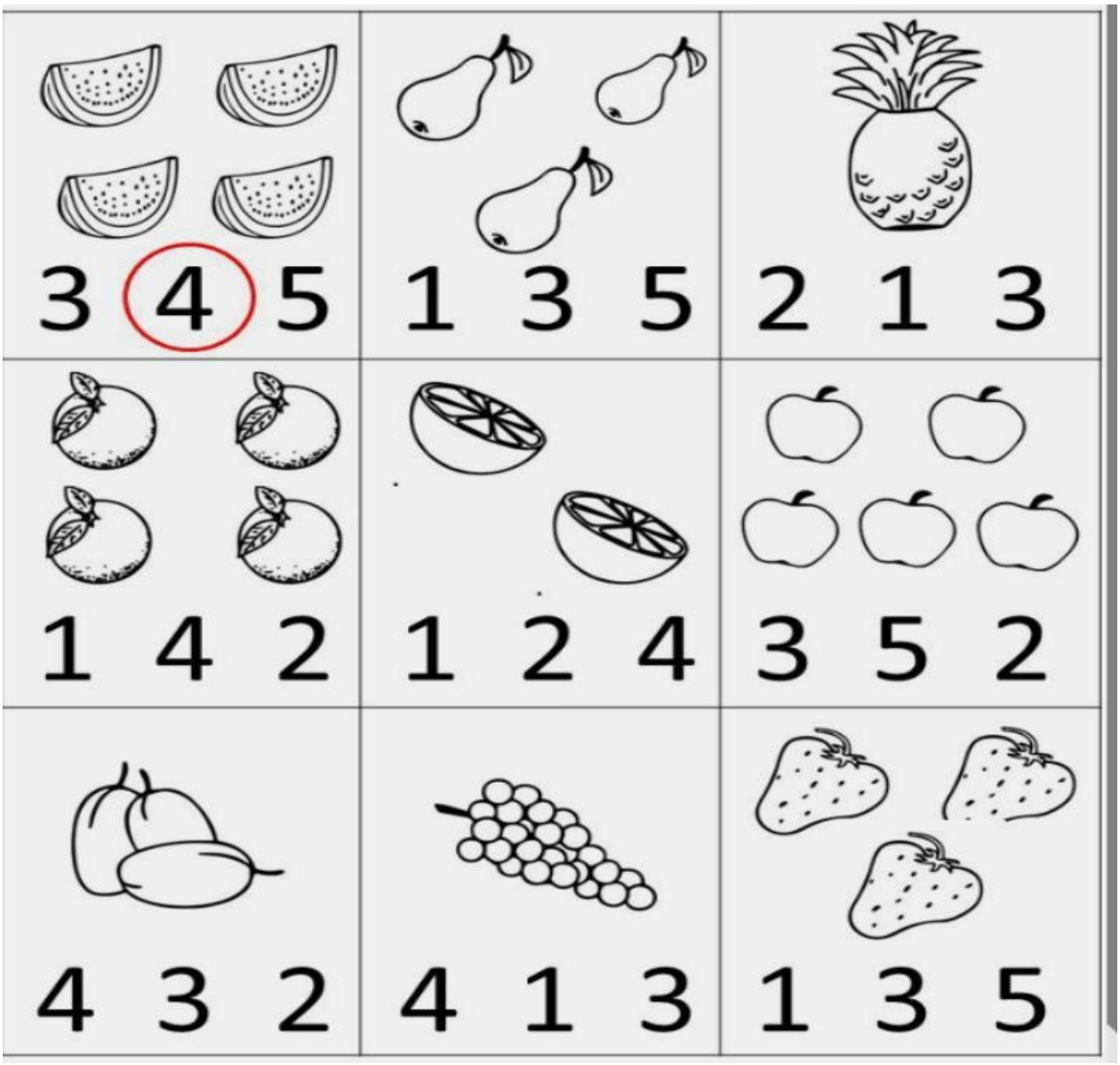

Count and Encircle the correct number.

2.Do as directed.

Fill in the boxes.

What comes after?	What comes before?
12	18
19	20
21	24
29	27
33	30
42	32
47	38
49	40
52	43