Date - _____ Topic – Subtract with the help of Abacus

Name - _____

Grade - _____ Remarks

Subtract these numbers using Abacus:

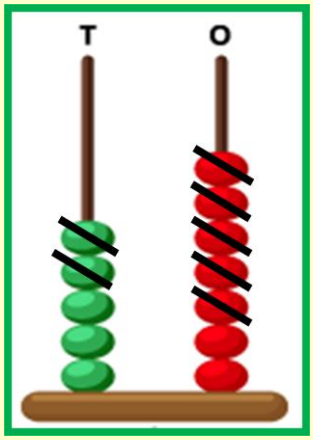

57 - 24 = 33

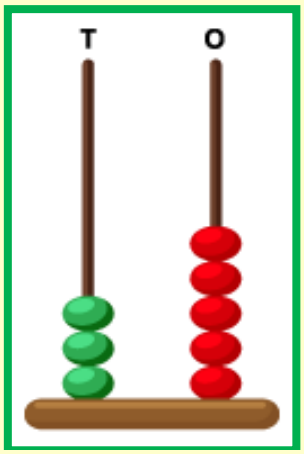

35 - 13 = ☐

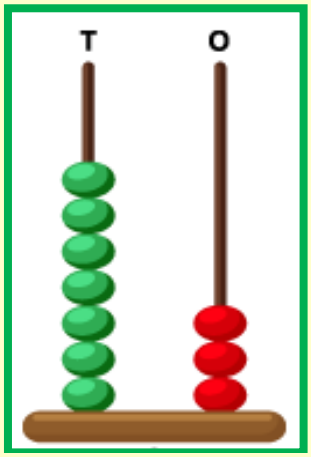

73 - 42 = ☐

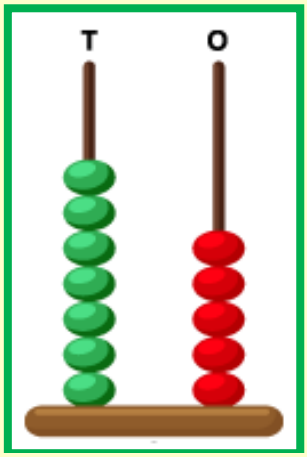

75 - 55 = ☐

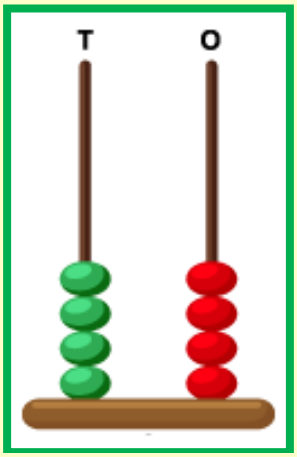

44 - 30 =

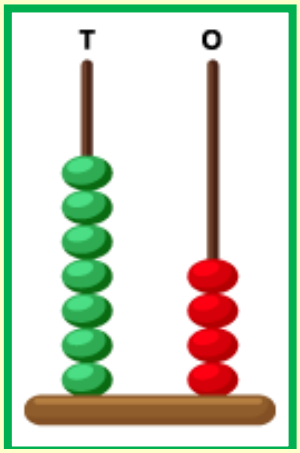

74 - 11 =

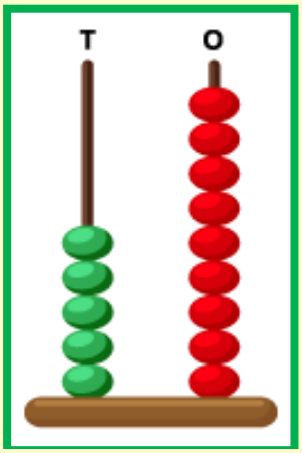

59 - 36 =

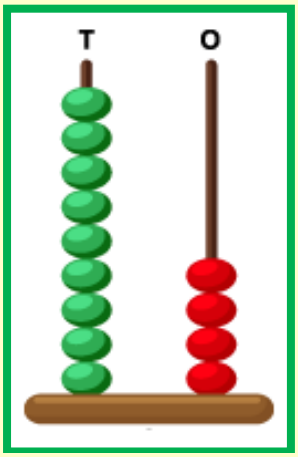

94 - 61 =

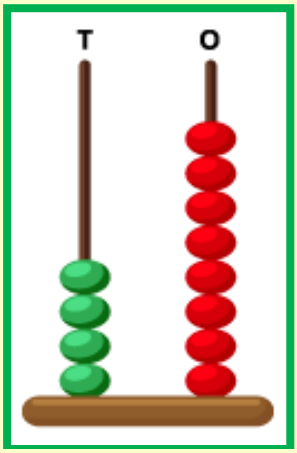

48 - 15 =

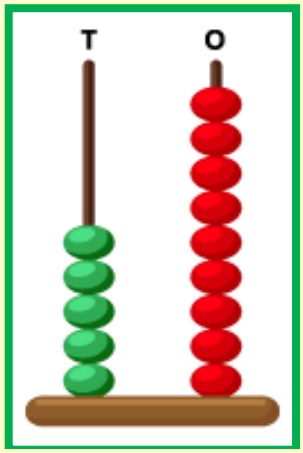

59 - 26 =